DATA:_____/_____/_____

NOME:_____

atividadesdapoly.com.br

MATEMÁTICA

1 –

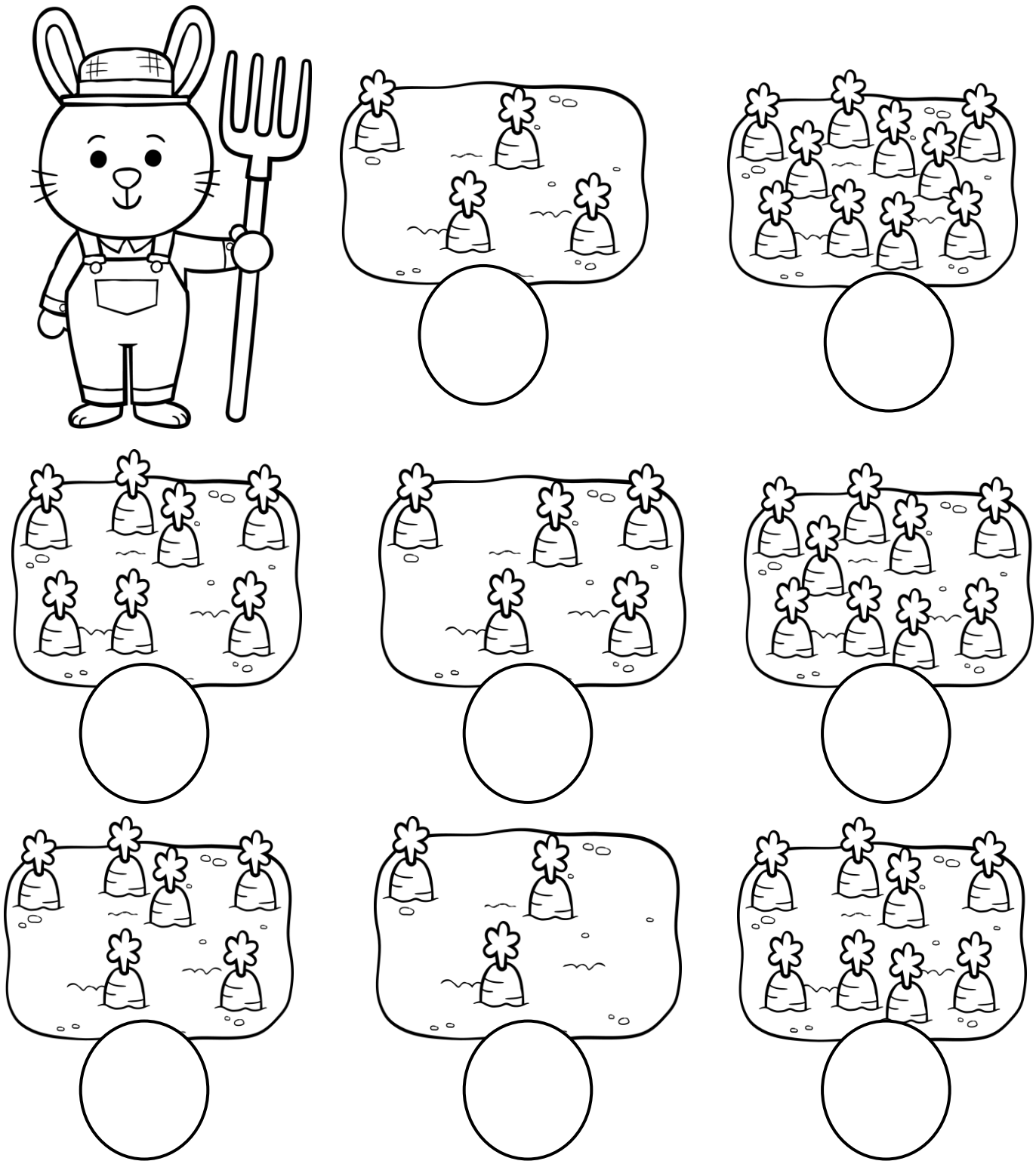

QUANTAS CENOURAS O COELHINHO PLANTOU EM CADA SEQUÊNCIA?

DATA:_____/_____/_____

NOME:_____

atividadesdapoly.com.br

MATEMÁTICA

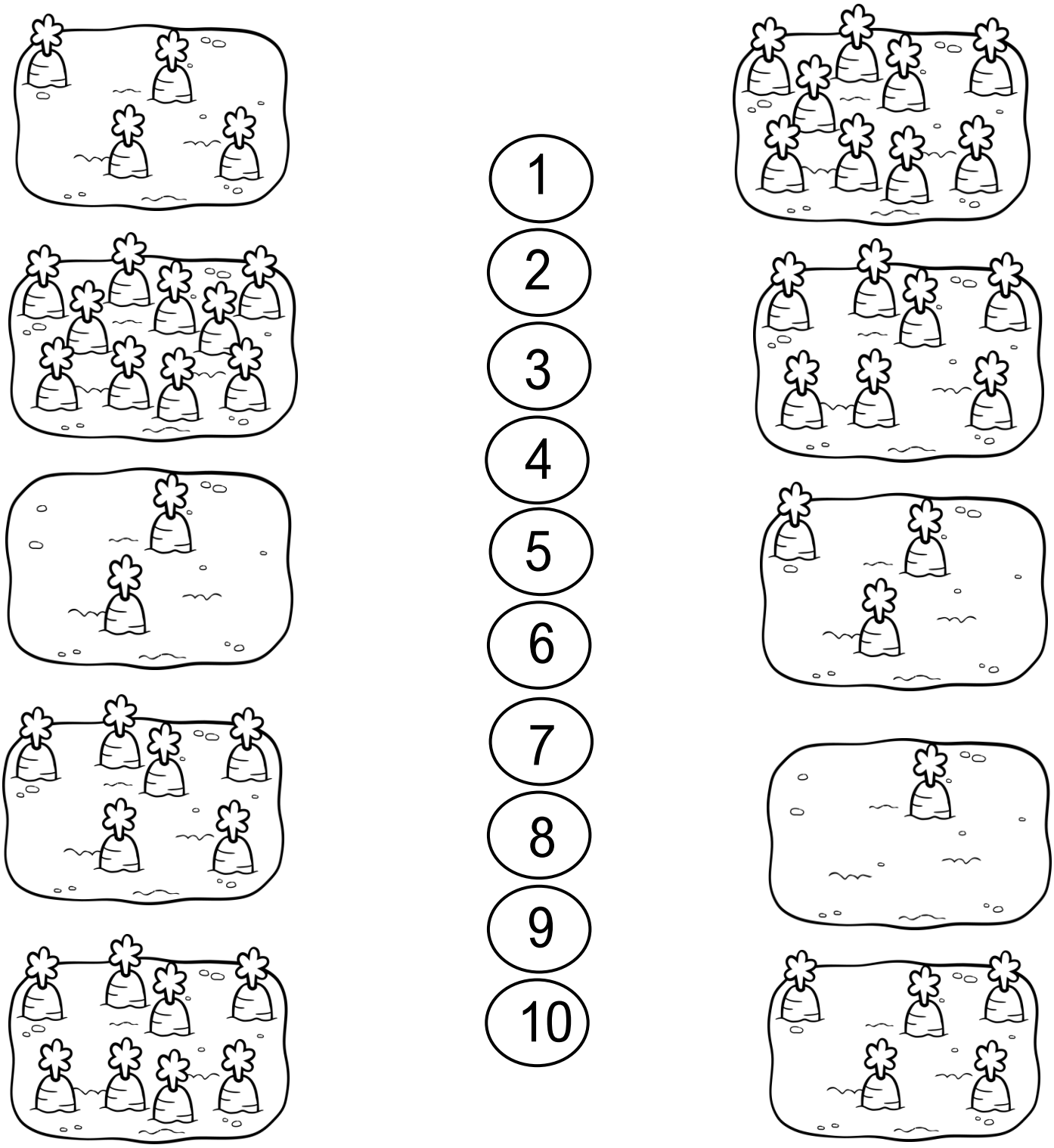

- QUANTAS CENOURAS HÁ EM CADA CONJUNTO? LIGUE CORRETAMENTE.

DATA:_____/_____/_____

NOME:_____

atividadesdapoly.com.br

MATEMÁTICA

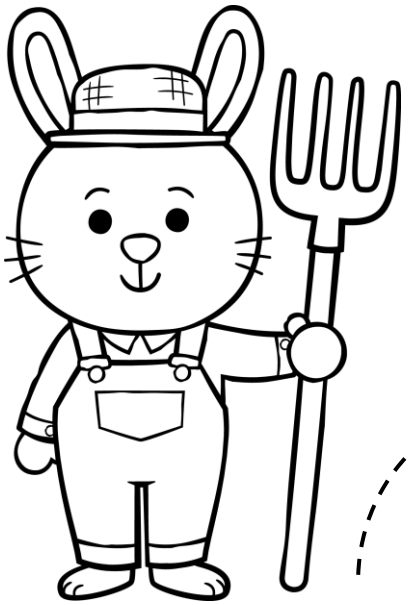

1 –

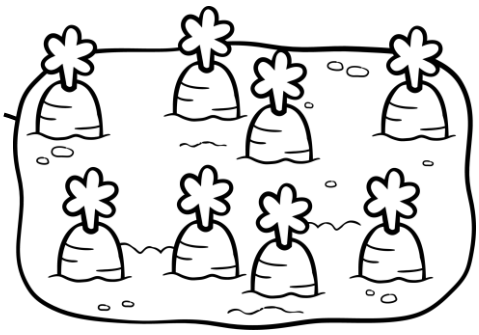

LEVE O COELHINHO ATÉ O PLANTIO DE CENOURAS.

TERMOS DE USO

ESSAS ATIVIDADES FORAM ELABORADAS POR POLIANA MARTINS DE SOUSA PEREIRA E CEDIDAS PARA USO PESSOAL E APOIO PEDAGÓGICO. TODAS AS ATIVIDADES SÃO PROTEGIDAS PELA LEI DOS DIREITOS AUTORAIS, DE NO 9.610/98 - PROIBINDO CÓPIAS PARA OUTROS SITES, GRUPOS DO TELEGRAM, GRUPOS DE WHATSAPP, BLOGS OU REDES SOCIAIS.

CURTA, APROVEITE E ME SEGUE LÁ NO INSTAGRAM

https://www.instagram.com/poliana_pr/

OU NO BLOG: https://atividadesdapoly.com.br/

DIREITOS DE IMAGENS

LittleRed's CLIP ART